Year 9F Homework – Half Term 2

Homework 1 – Due: _____

Make sure you log on to HegartyMaths for help if you need it.
The clip number is shown with the topic.

Multiplying Decimals (48)

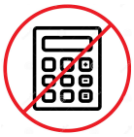

$$3 \times 1.2$$

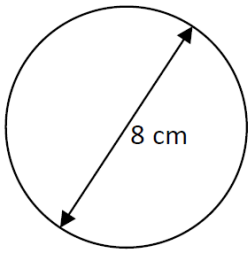

Circumference (534)

Calculate the circumference $(2dp)$:

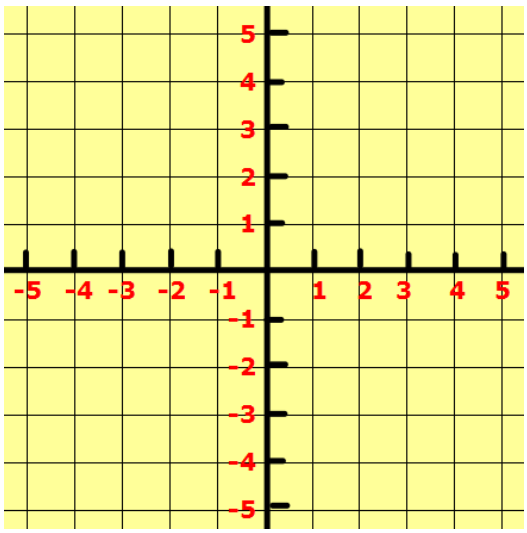

Drawing Straight Line Graphs (206)

Complete the table of values and plot:

$$y = 4x + 3$$

x	-3	-2	-1	0	1	2	3
y							

Homework 2 – Due: _____

Log onto HegartyMaths to watch the video and complete the quiz online. **Topic:** _____

My score was: _____

Homework 3 – Due: _____

Make sure you log on to HegartyMaths for help if you need it.
The clip number is shown with the topic.

Multiplying Decimals (48)

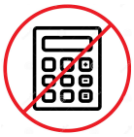

0.3 x 1.2

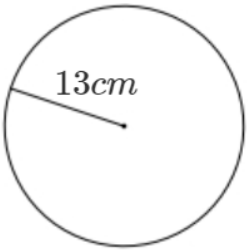

Circumference (534)

Calculate the circumference ($2dp$):

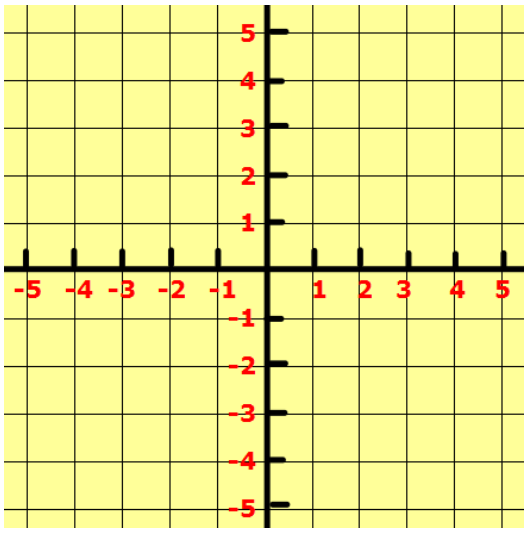

Drawing Straight Line Graphs (206)

Complete the table of values and plot:

y = 5x - 2

x	-3	-2	-1	0	1	2	3
y							

Homework 4 – Due: _____

Log onto HegartyMaths to watch the video and complete the quiz online. **Topic:** _____

My score was: _____

Homework 5 – Due: _____

Make sure you log on to HegartyMaths for help if you need it.
The clip number is shown with the topic.

Multiplying Decimals (48)

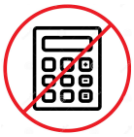

2 x 0.88

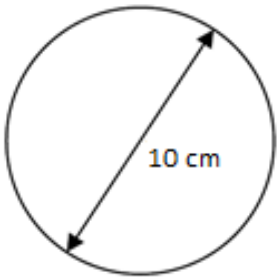

Circumference (534)

Calculate the circumference ($2dp$):

Drawing Straight Line Graphs (206)

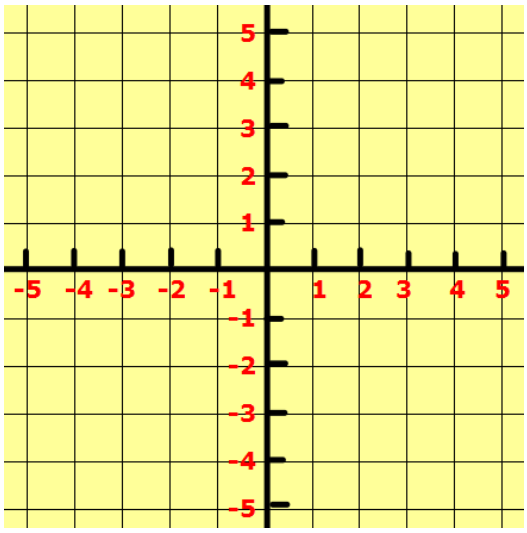

Complete the table of values and plot:

y = 4x - 1

x	-3	-2	-1	0	1	2	3
y							

Homework 6 – Due: _____

Log onto HegartyMaths to watch the video and complete the quiz online. **Topic:** _____

My score was: _____